Count sides on 2D shapes

1 Complete the sentences to describe the shapes.

a) 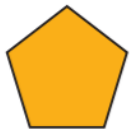

A pentagon has ☐ sides.

b) 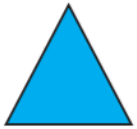

A triangle has ☐ sides.

c) 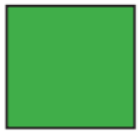

A _____ has ☐ sides.

d) 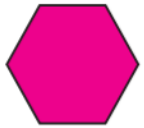

A _____ has ☐ sides.

2

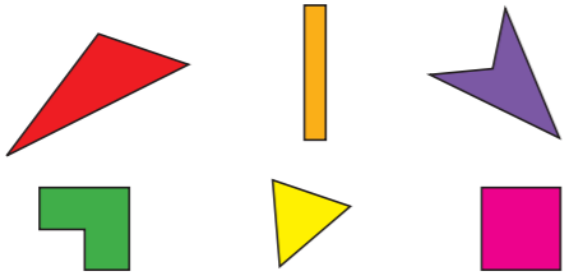

Which shapes have 4 sides?

Did your partner choose the same shapes?

3

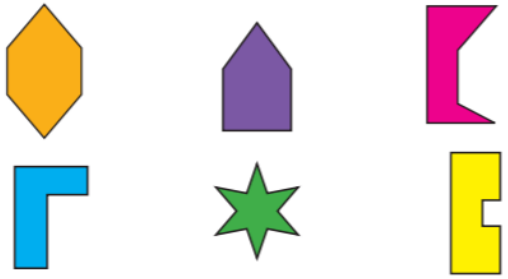

Which shapes have 6 sides?

Compare answers with a partner.

4 Complete the table.

Name	Shape	Number of sides
	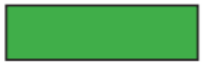	
		3
pentagon		
		6
square		
		8
	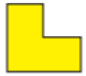	

© White Rose Maths 2019

Count vertices on 2D shapes

1 Complete the sentences to describe the shapes.

a)

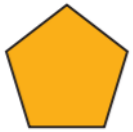

A pentagon has ☐ vertices.

b)

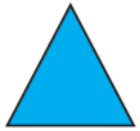

A triangle has ☐ vertices.

c)

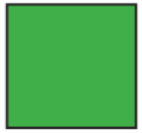

A _____ has ☐ vertices.

d)

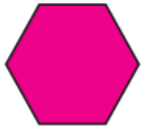

A _____ has ☐ vertices.

2

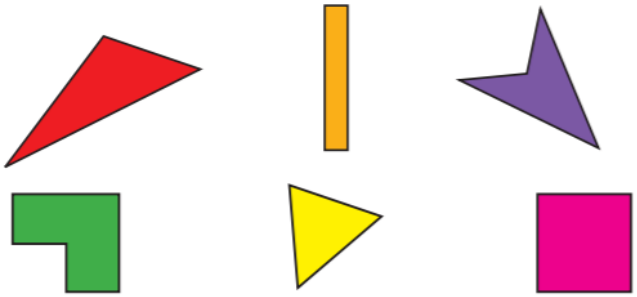

Which shapes have 4 vertices?

Compare answers with a partner.

3

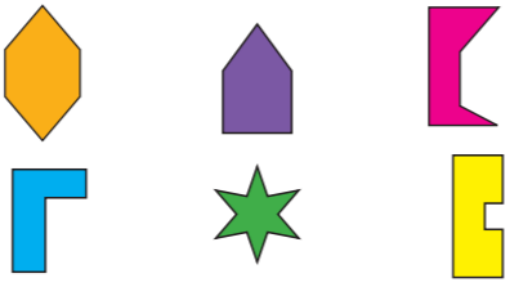

Which shapes have 6 vertices?

Talk to a partner about your answers.

4 How many vertices does each shape have?

a)

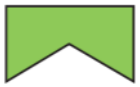

b)

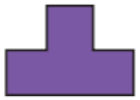

c)

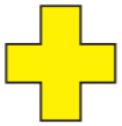

d)

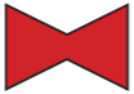

e)

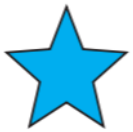

f)

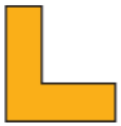

How did you count the vertices?

© White Rose Maths 2019