Bullet Train Times - Minutes Past

What times are the trains due to arrive?

1.

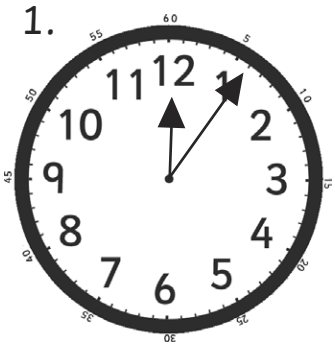

minutes past 12

2.

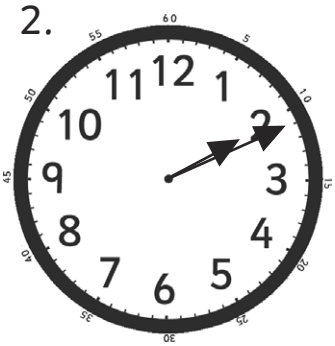

minutes past 2

3.

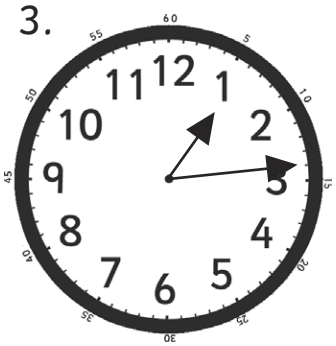

minutes past 1

4.

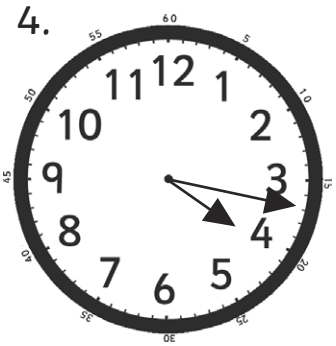

minutes past 4

5.

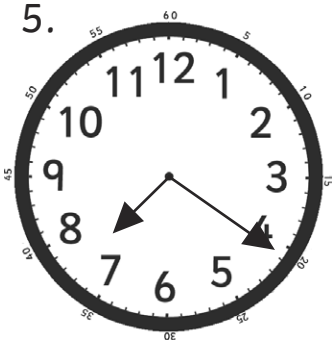

6.

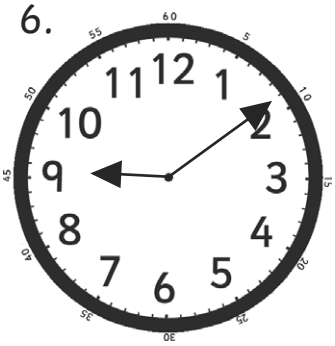

7.

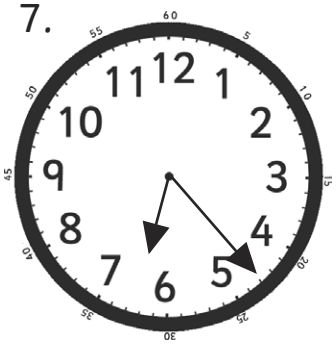

8.

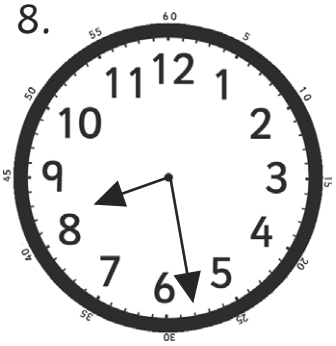

Draw the hands on these clocks to show the exact time.

9.

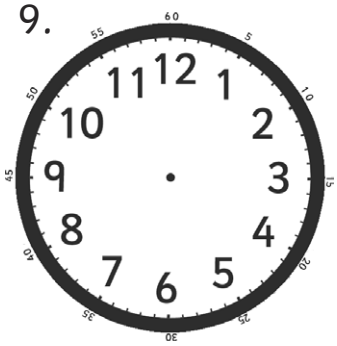

18 minutes past 3

10.

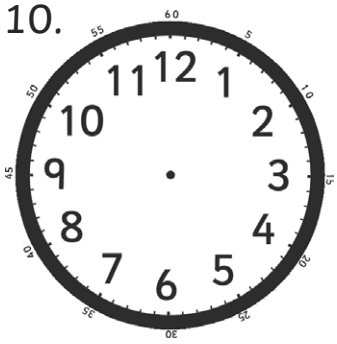

7 minutes past 4

11.

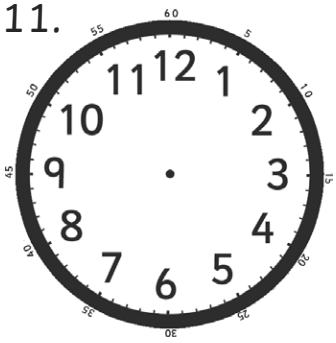

9 minutes past 10

12.

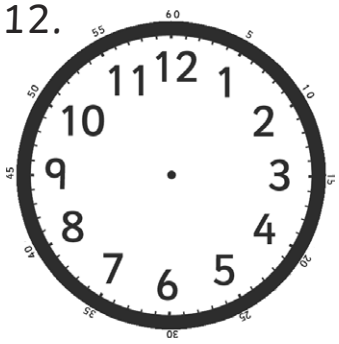

24 minutes past 8

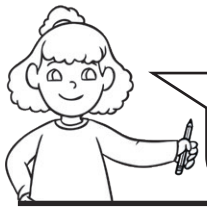

Remember, the big hand indicates the minute and the small hand indicates the hour.

visit twinkl.com

Bullet Train Times - Minutes Past

What times are the trains due to arrive?

1.

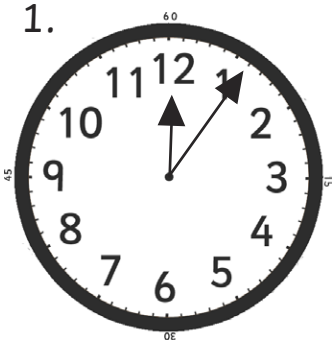

2.

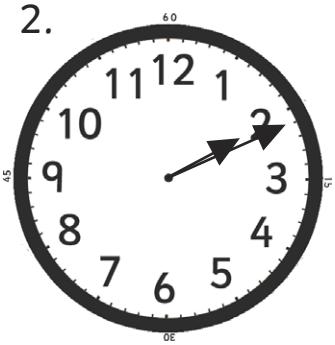

3.

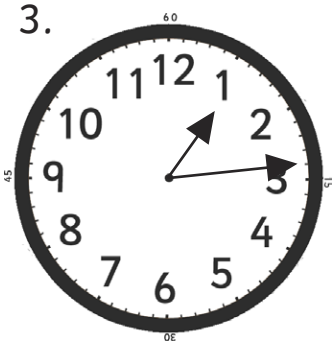

4.

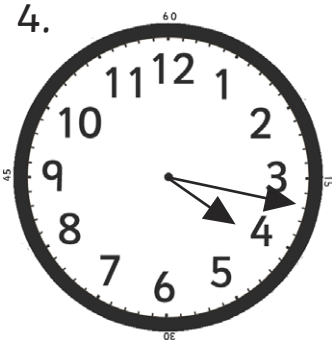

5.

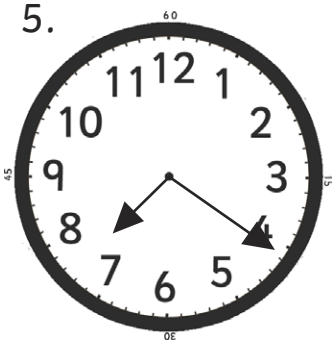

6.

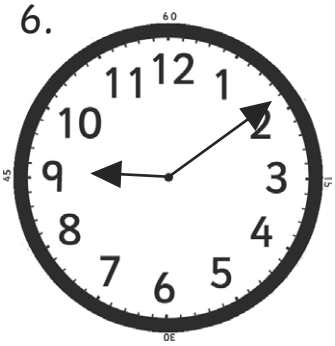

7.

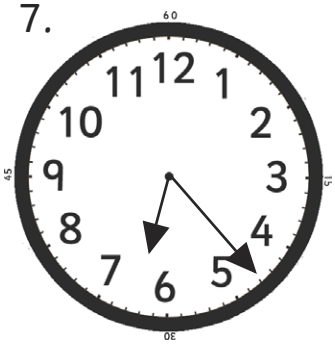

8.

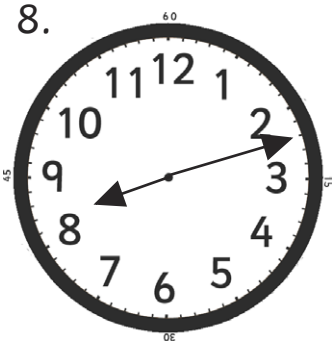

Draw the hands on these clocks to show the exact time.

9.

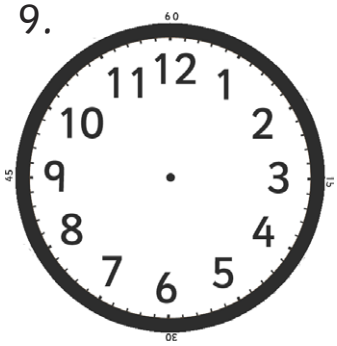

18 minutes past 3

10.

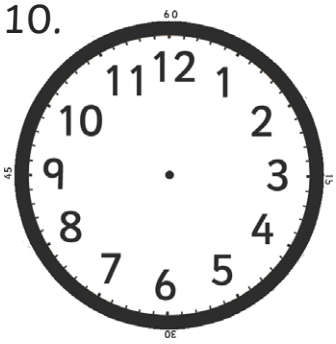

18 minutes past 4

11.

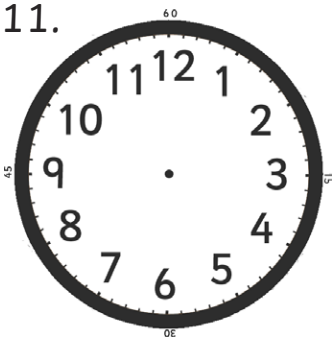

9 minutes past 10

12.

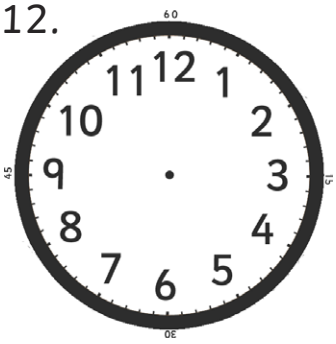

24 minutes past 8

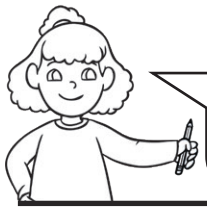

Remember, the big hand indicates the minute and the small hand indicates the hour.

visit twinkl.com

Bullet Train Times - Minutes Past

What times are the trains due to arrive?

1.

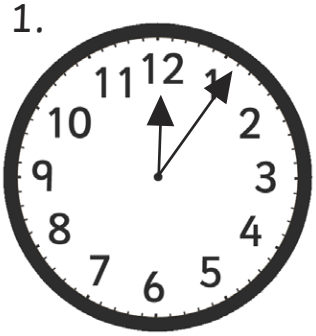

2.

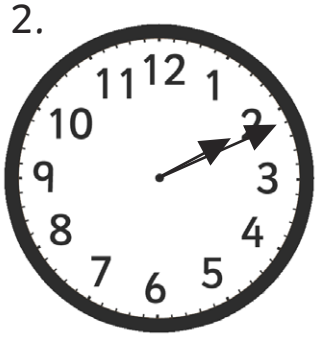

3.

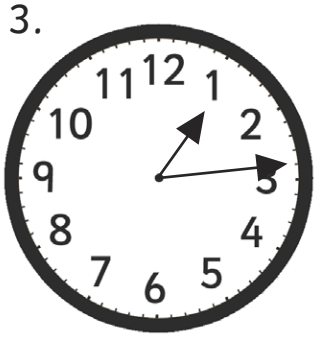

4.

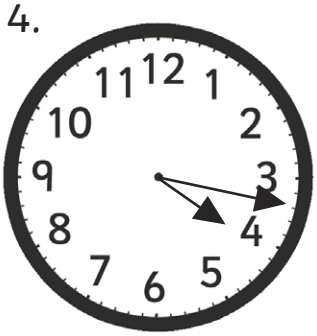

_____ _____ _____ _____

_____ _____ _____ _____

Draw the hands on these clocks to show the exact time.

5.

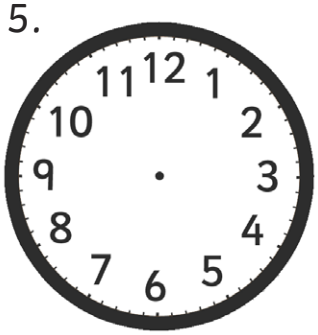

18 minutes past 3

6.

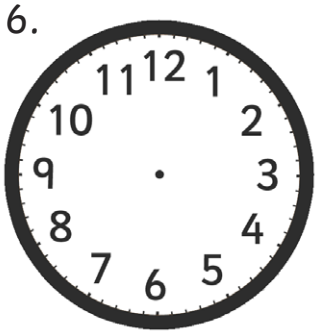

9 minutes past 10

7.

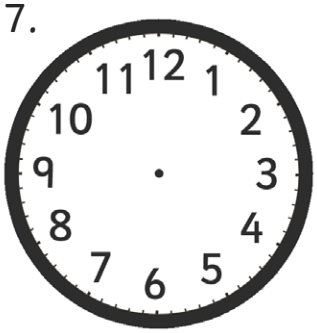

24 minutes past 8

8.

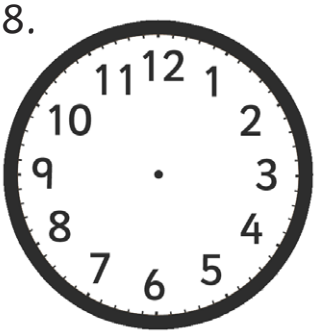

18 minutes past 4

9.

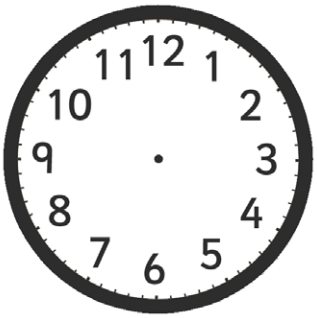

A train was supposed to arrive at 6 minutes past 3, but was delayed by 12 minutes. Draw on the hands to show when it will arrive.

10.

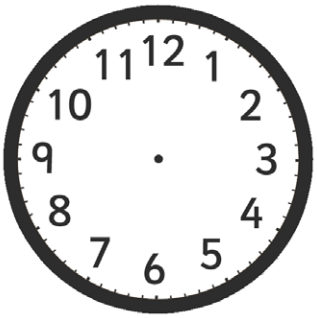

Another train was supposed to arrive at 3 minutes past 6, but was delayed by 24 minutes. Draw on the hands to show when it will arrive.

visit twinkl.com