Describe Turns

1. Match the pictures to the turns they have made.

A.

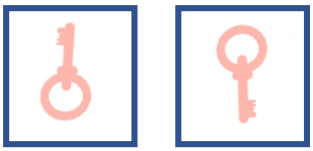

B.

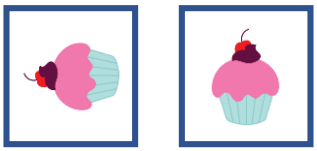

C.

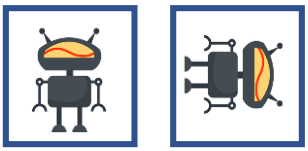

Quarter turn

Half turn

Quarter turn

D

VF
HW/Ext

2. Which image has not made a quarter turn?

A.

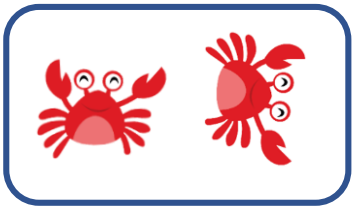

B.

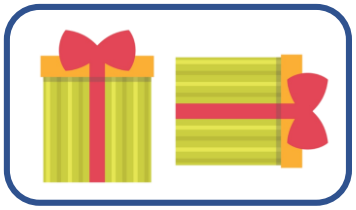

C.

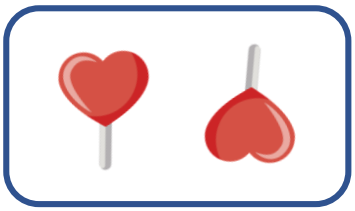

D.

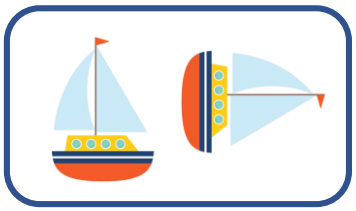

D

VF
HW/Ext

3.

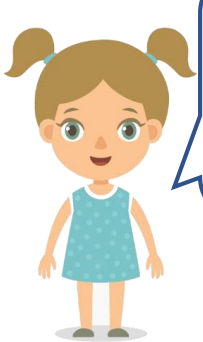

Who is accurately describing the turn the toy duck has made? Explain your answer.

It has made a quarter turn this way:

Sophie

start

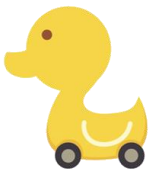

finish

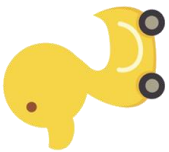

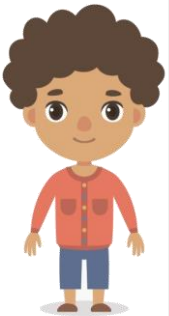

It has made a quarter turn this way:

Ben

D

RPS
HW/Ext

© Classroom Secrets Limited 2019