Measuring Lengths and Heights

We are beginning to measure lengths and heights.

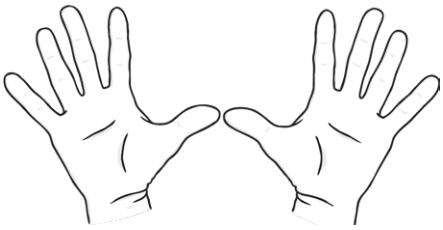

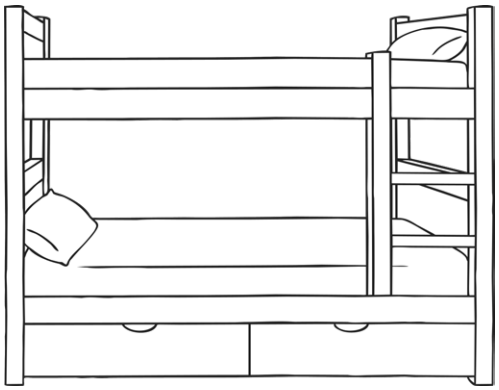

Measure your bed using your hands.

My beds is _____ hands long.

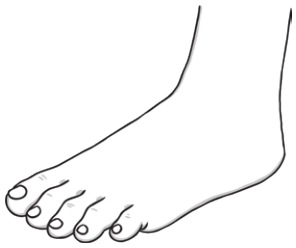

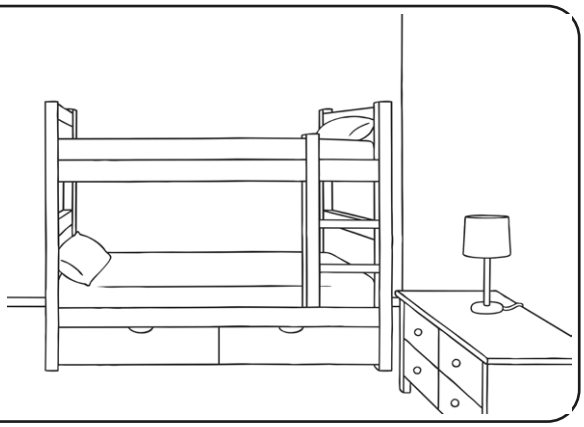

Measure your bedroom using your feet.

My bedroom is _____ feet long.

What else can you measure using your feet?

Draw what you have measured here and write how many feet it took to measure it.

_____ feet

Measuring Lengths and Heights

We have been learning to use a ruler to measure lengths and heights in centimetres.

Use a ruler to measure these objects:

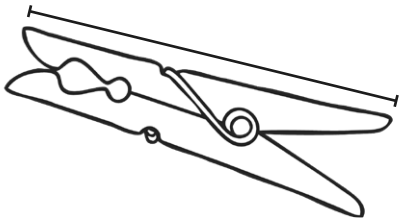

The peg is _____ cm

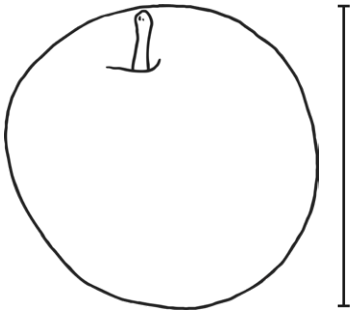

The apple is _____ cm

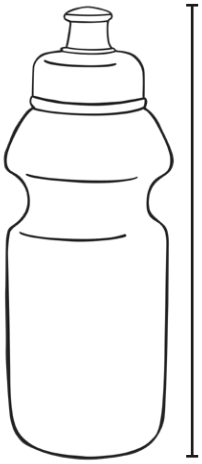

The bottle is _____ cm

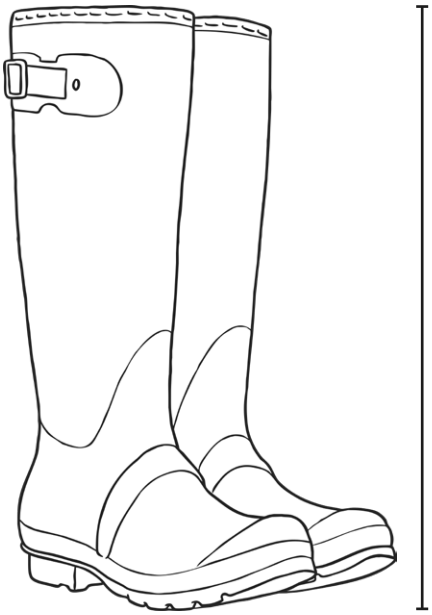

The boots are _____ cm

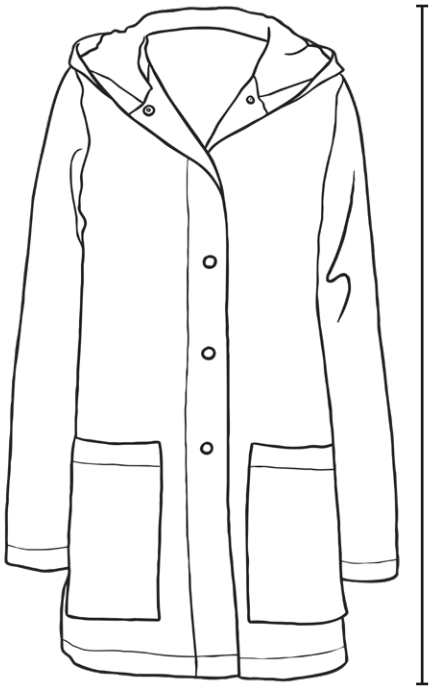

The raincoat is _____ cm

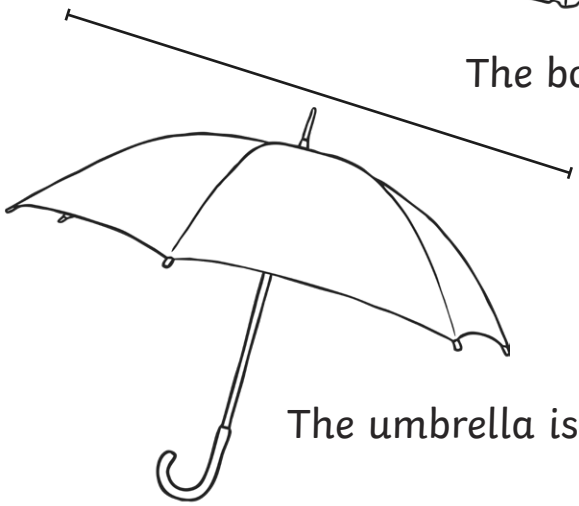

The umbrella is _____ cm

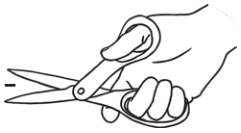

Cut out this ruler and use it to measure the objects.

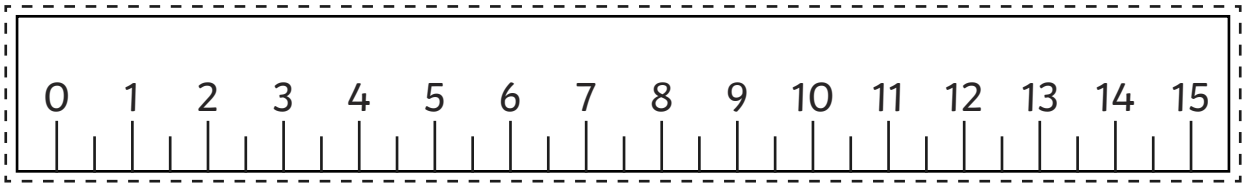

Measuring Lengths and Heights

We have been learning to use a ruler to measure lengths and heights in centimetres.

Find these objects at home and measure them using the ruler on the edge of this page.

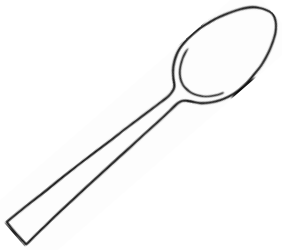

My spoon is _____ cm

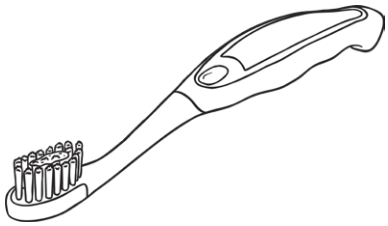

My toothbrush is _____ cm

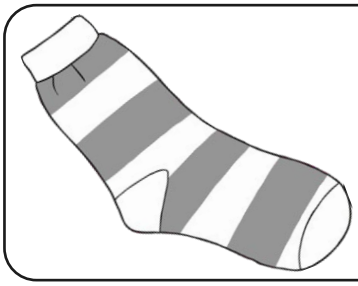

My sock is _____ cm

Pick two objects of your own. Draw them and measure them with the ruler.

visit twinkl.com