WALT: Identify properties of 3D shapes

WILF: Look at 3D shape, complete the table - vertices, faces, edges.

3D Shape	Number of Straight Edges	Number of Curved Edges	Number of Vertices	Does it roll?	Does it Stack?
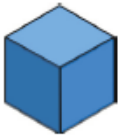 Cube					
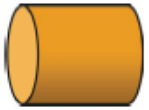 Cylinder					
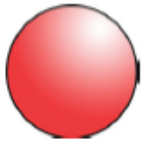 Sphere					
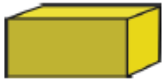 Cuboid					
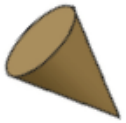 Cone					
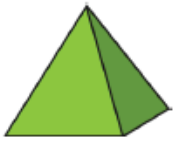 Square-Based Pyramid					

twinkl.co.uk