WALT: Count in multiples of 2, 5 and 10

WILF: Look at value of coin, count in multiples, how many altogether? Write answer.

Look closely at how much the coins are worth.	Total amount
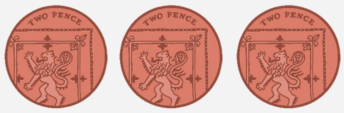	
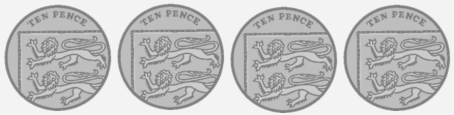	
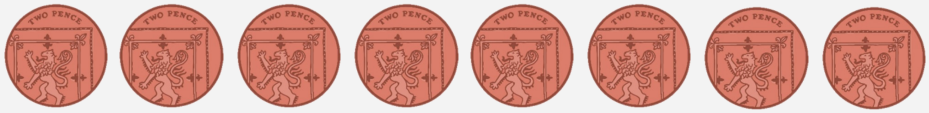	
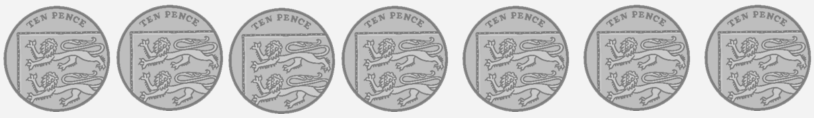	
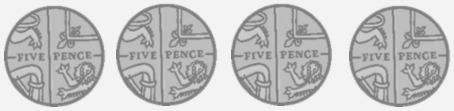	
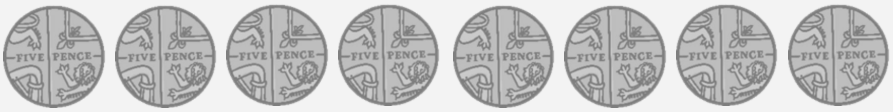	
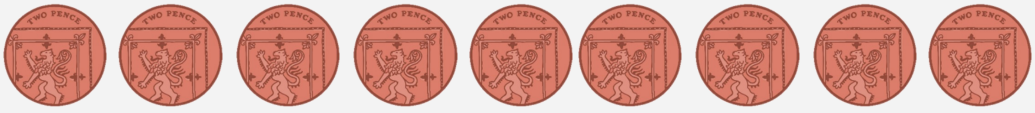	
Challenge: Can you make these amounts using 2p, 5p or 10p's?	
	12p
	20p