1.

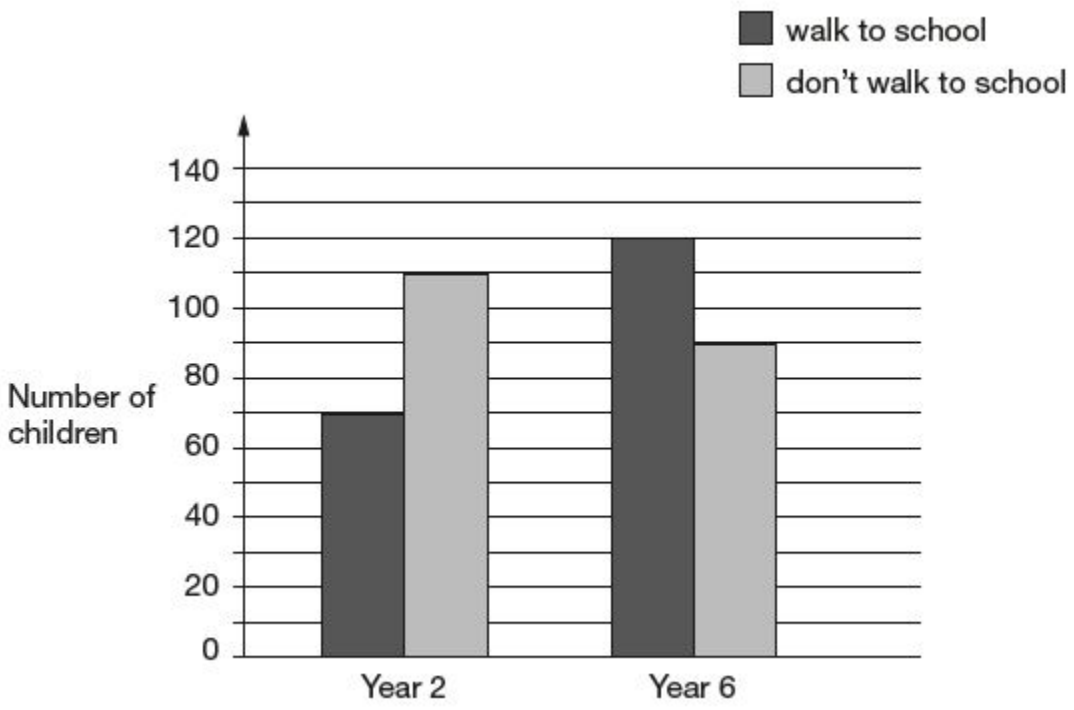

William asks the children in Year 2 and Year 6 if they walk to school.

This graph shows the results.

Altogether, how many children **don't** walk to school?

1 mark

How many **more** Year 6 children than Year 2 children walk to school?

1 mark

2.

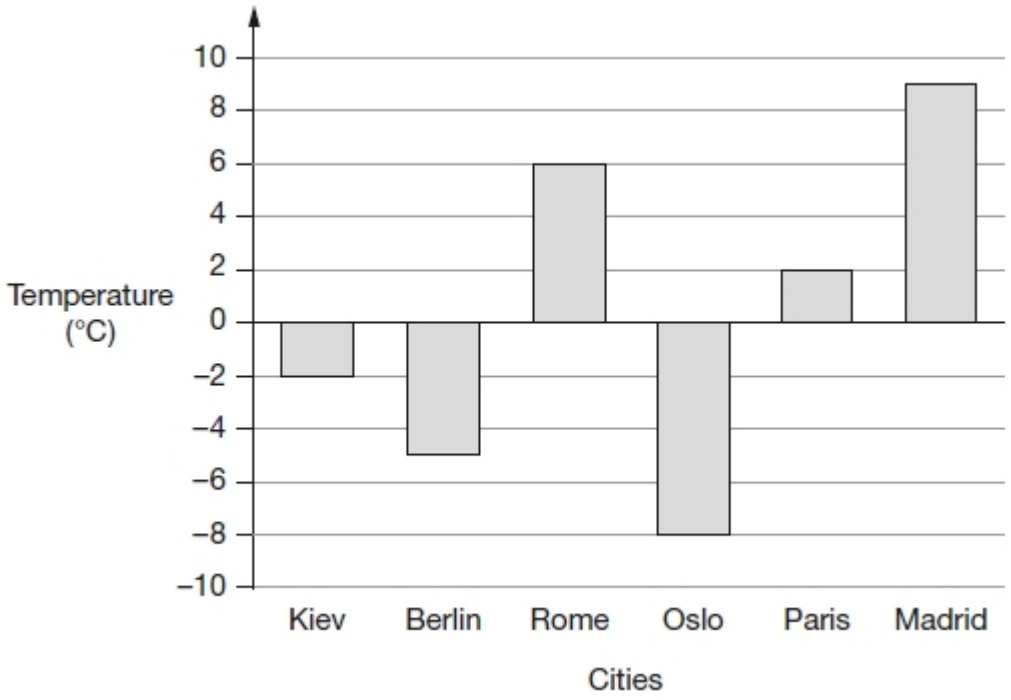

This graph shows the temperature in six cities on one day in January.

Which city was 4 degrees **warmer** than Kiev?

_____

1 mark

What was the **difference** between the temperature in Oslo and the temperature in Berlin?

°C

1 mark

3.

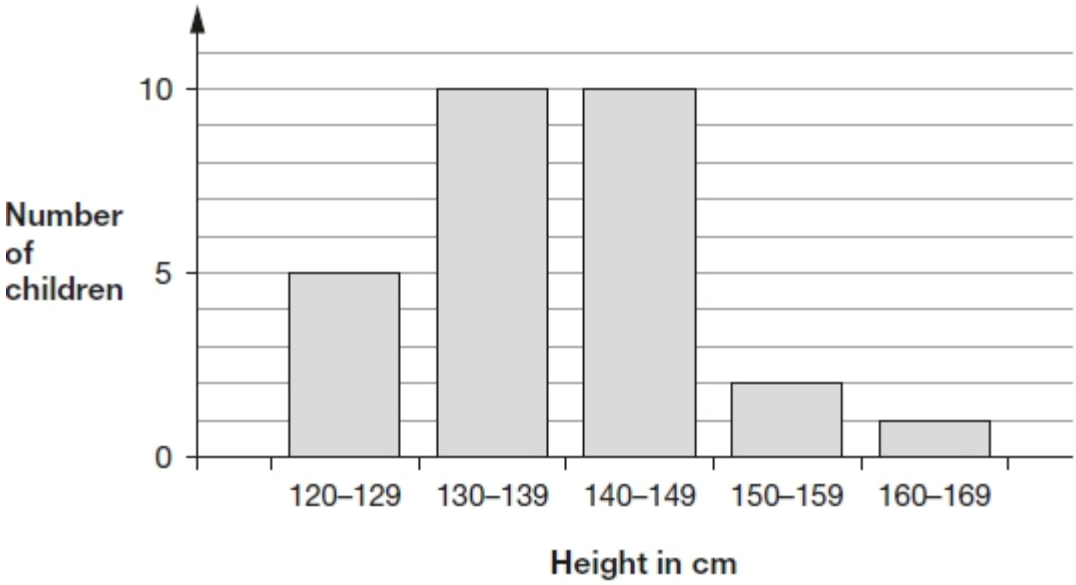

The graph shows the heights of 28 children in Alfie's class, to the nearest centimetre.

Alfie is 153 cm tall.

He says,

'Only one person in my class is taller than I am.'

Emma says,

'You can't tell this from the graph.'

Explain why Emma is correct.

1 mark

4.

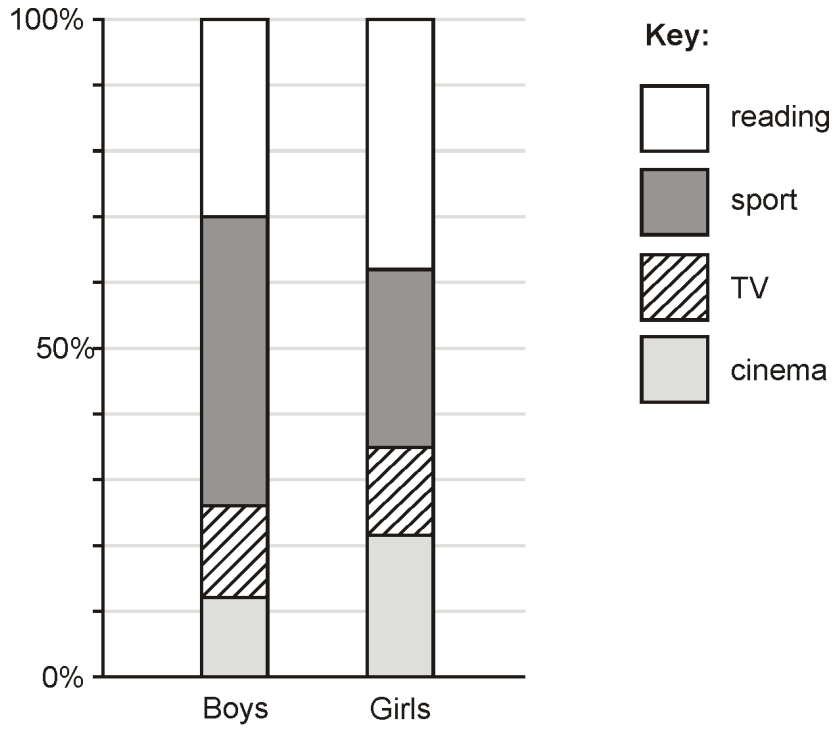

Alfie asks some boys and girls about their favourite hobby.

He shows the results on a graph.

The graph shows that **44%** of boys chose sport.

Estimate the percentage of **girls** who chose sport.

%

1 mark

120 boys chose reading.

Estimate the **number** of boys who chose **cinema**.

boys

1 mark

5.

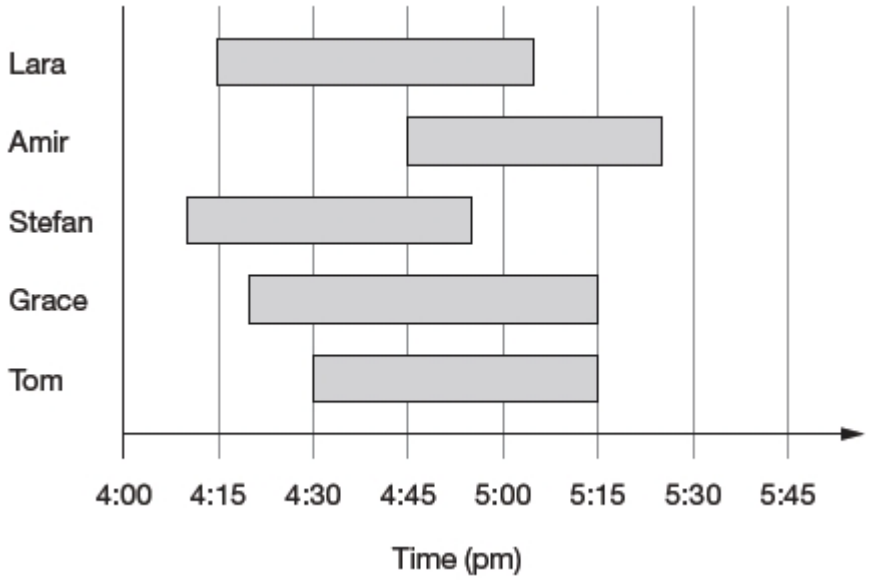

This chart shows the times when 5 children were at a swimming pool one afternoon.

Who was the next person to arrive after Stefan?

1 mark

Who spent the longest time at the swimming pool?

1 mark